Vehicle Subtraction

Count the vehicles. Then cross out the number of vehicles to subtract them. Write your answer in the box.

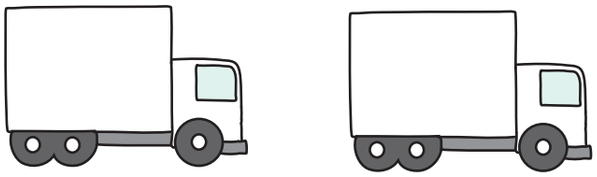

2 - 2 = ☐

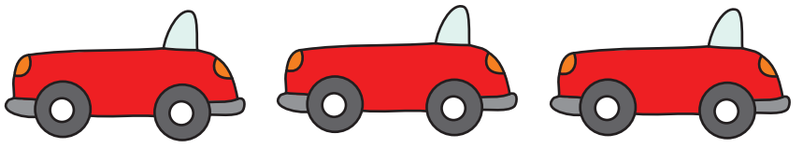

3 - 1 = ☐

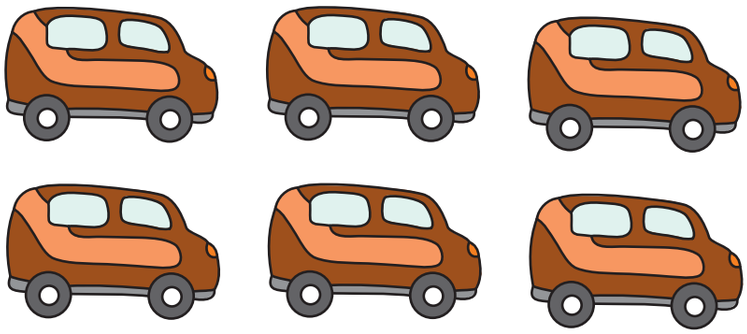

6 - 2 = ☐

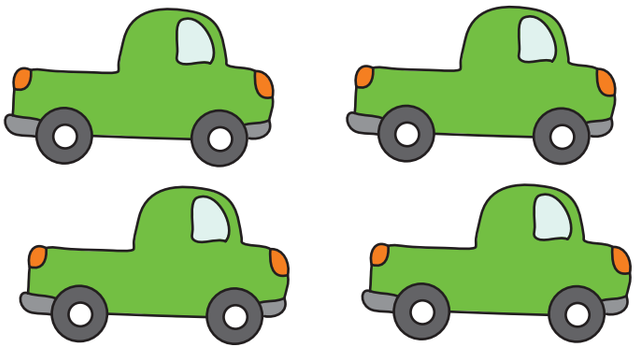

4 - 1 = ☐

© 2007 - 2020 Education.com

Vehicle Subtraction

Count the vehicles. Then cross out the number of vehicles to subtract them. Write your answer in the box.

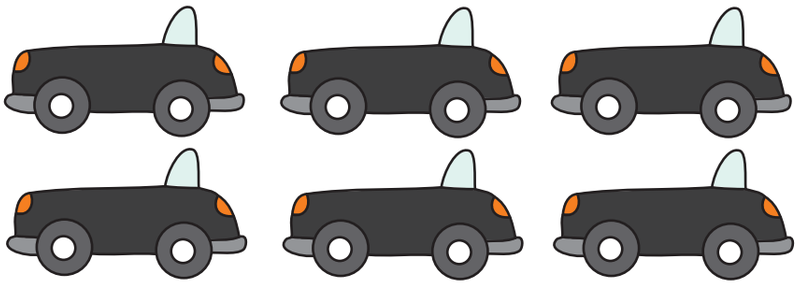

6 - 4 =

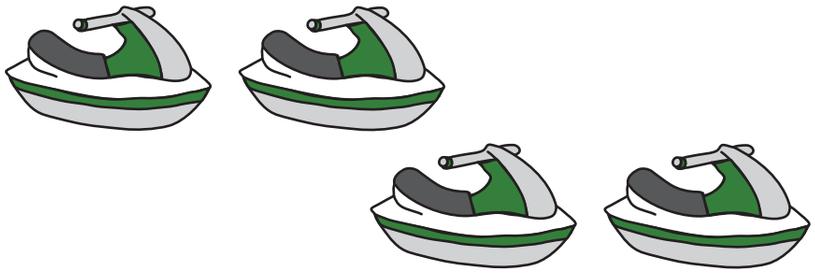

4 - 2 =

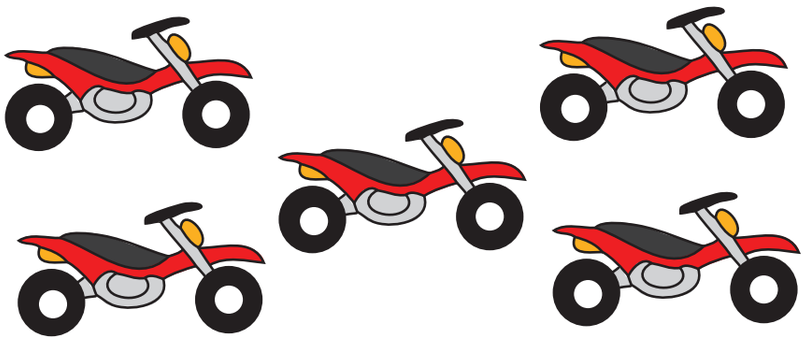

5 - 3 =

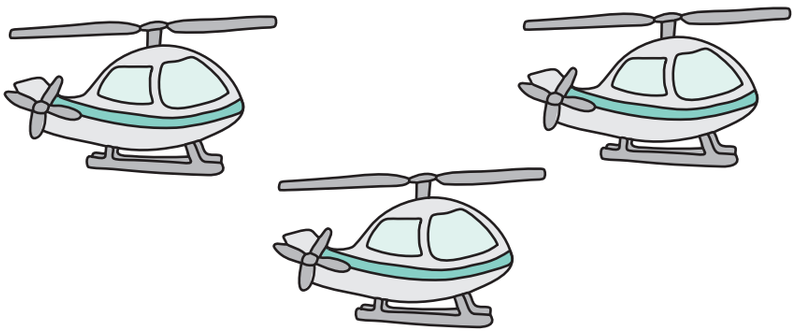

3 - 1 =

© 2007 - 2020 Education.com